Chem 331

Exam #2

Friday, October 24, 2008

Name _____

This is an open-book, open notes exam. Please show your work in detail.

1.

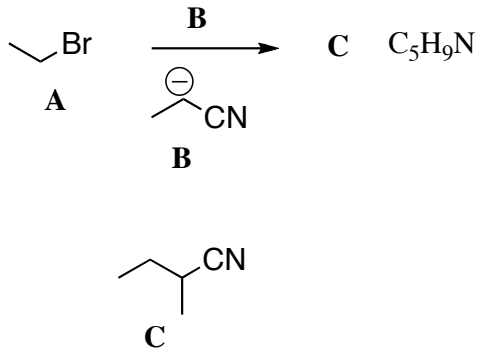

(20 points) Draw the structures of **B** and **C**.

C C_5H_9N

^{13}C NMR	**^{1}H NMR**
122.9, s	1.09, t, J = 7.6 Hz, 3H
27.3, t	1.28, d, J = 7.9 Hz, 3H
27.1, d	1.63, m, 2H
17.6, q	2.57, m, 1H
1.4, q	

2.

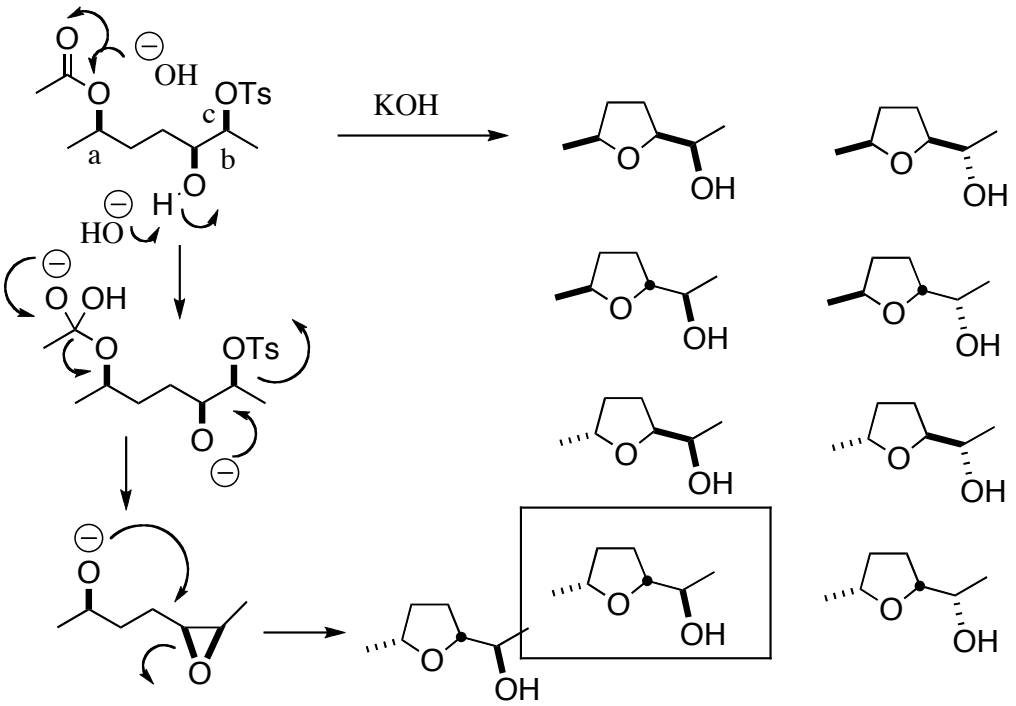

(20 points) Indicate the expected major product. Explain your reasoning in detail.

Stereogenic centers: b and c are inverted, a is unchanged

3.

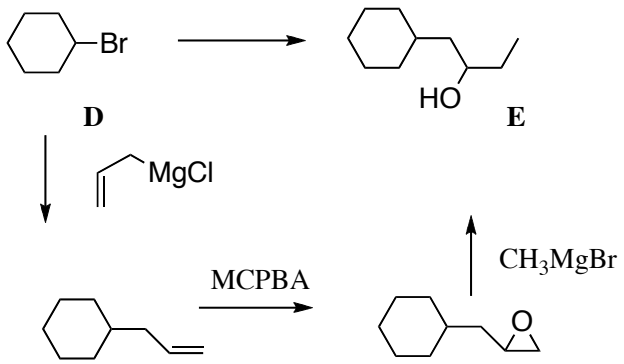

(20 points) Outline the synthesis steps to convert **D** into **E**. In addition to **D**, you may use any piece that contributes three or fewer carbons to the final product.

4.

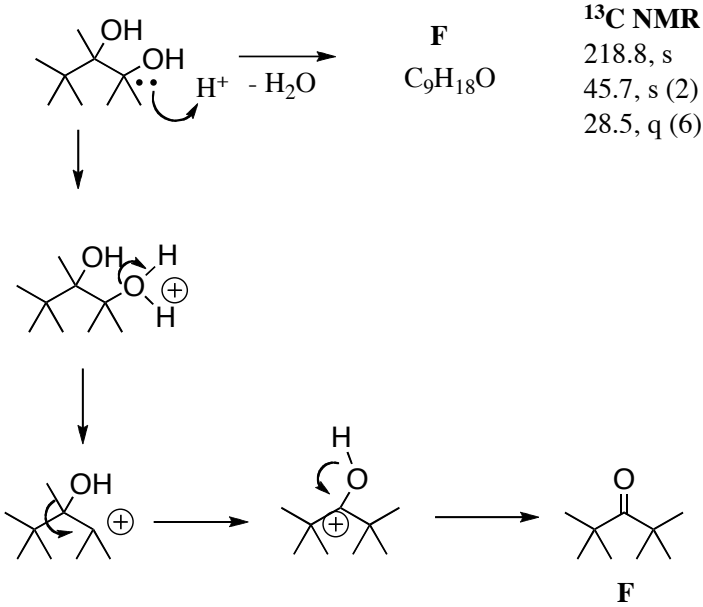

(20 points) Deduce the stucture of **F**, and draw an arrow-pushing mechanism for the transformation.

^{13}C NMR	**^{1}H NMR**
218.8, s	1.25, s, 18H
45.7, s (2)	
28.5, q (6)	

5. (20 points) Draw a detailed arrow-pushing mechanism for the following transformations. For each transformation, 3 points for correctly showing the mapping of the starting material onto the product, and 7 points for the arrow-pushing mechanism.

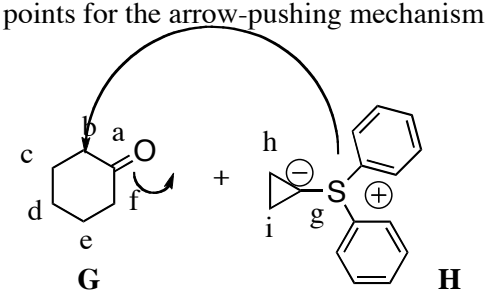

bb	bf
g-S	g-a
a-O	g-O

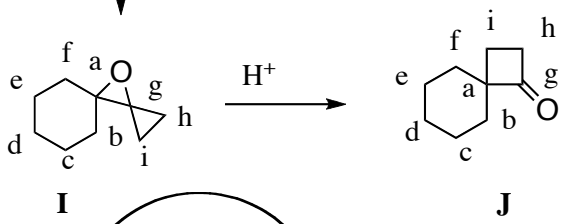

bb	bf
a-O	g-O
g-i	a-i

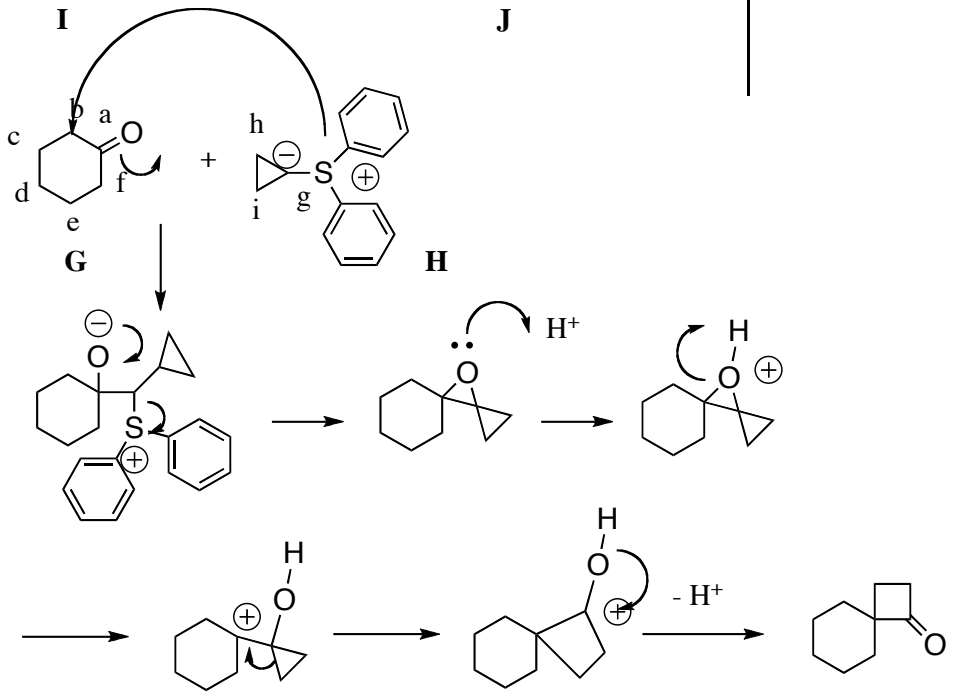