Chem 331
Exam #1
Friday, September 22, 2006

Name _____

This is an open-book, open notes exam. Please show your work in detail.

1. (10 points) Give the proper IUPAC name for each of the following:

a.

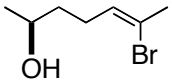

(2S)-(5Z)-6-bromo-5-hepten-2-ol

b.

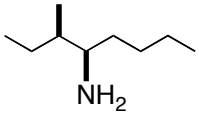

(1R)-1-((1R)-1-methylpropyl)pentanamine

2. (10 points) Draw each of the following structures.

a.

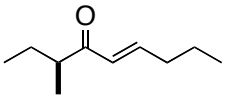

(3S)-(5E)-3-methyl-5-nonen-4-one

b.

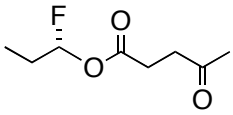

(1S)-1-fluoropropyl 4-oxopentanoate

3. (20 points) For each pair of structures, indicate whether they are the same, enantiomers or diastereomers.

a.

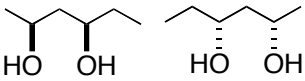

same

b.

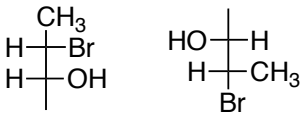

same

c.

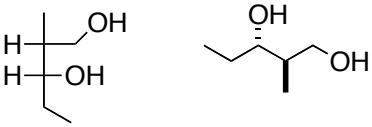

diastereomers

d.

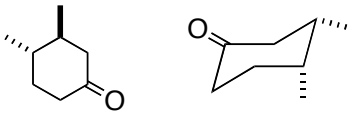

diastereromers

4. (20 points) For each pair of cyclohexanes, indicate which is the more stable. For each, explain your reasoning in detail.

a.

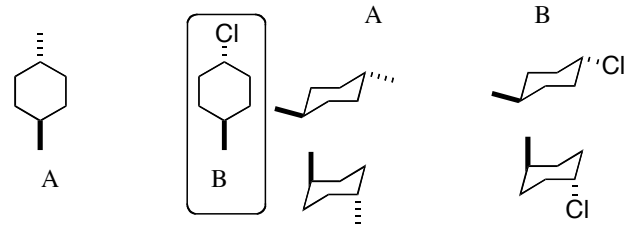

For both A and B, the more stable chairs (upper) have no energy cost, so we turn to the less stable chairs (lower). It is less costly to put Cl axial than methyl, so B is the more stable.

b.

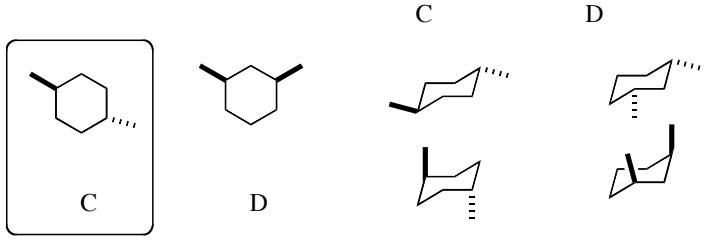

For both C and D, the more stable chairs (upper) have no energy cost, so we turn to the less stable chairs (lower). It is more costly to have the methyls 1,3 to each other rather than 1,3 to axial H's, so C is the more stable.

5.

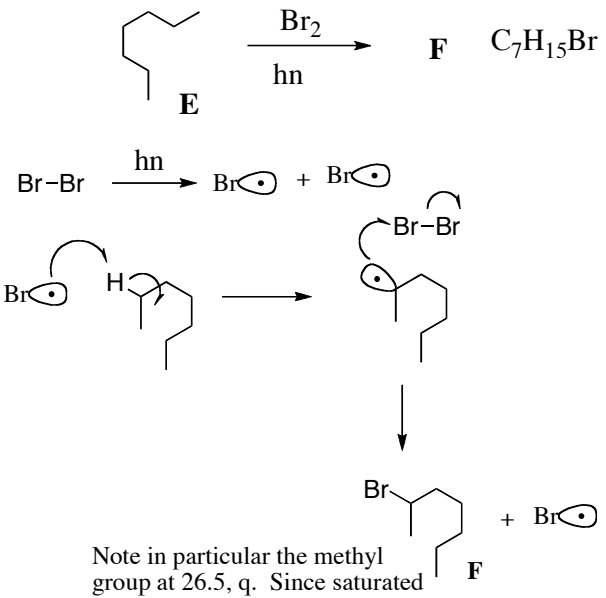

(20 points) Deduce the structure of **F**, and draw a detailed arrow-pushing mechanism for the transformation of **E** to **F**.

$C_7H_{15}Br$

^{13}C NMR:
14.0, q
22.5, t
26.5, q
27.4, t
31.2, t
41.2,
51.8, d

Note in particular the methyl group at 26.5, q. Since saturated methyl groups are at 14, q, this must be shifted somehow by the Br.

6.

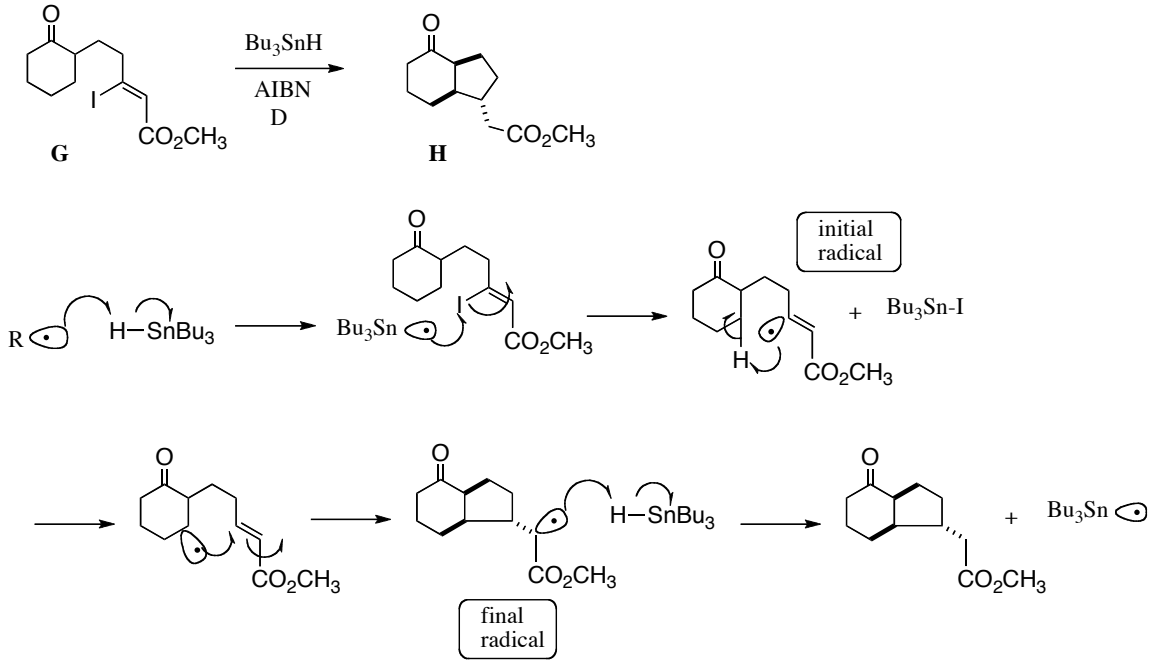

(20 points) Draw a detailed arrow-pushing mechanism for the transformation of **G** to **H**.