Chem 331

Name _____

Fall 2008
Homework #6
due: 10 a.m. Mon. Oct 20th

1.

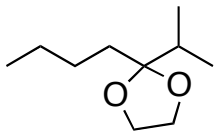

(10 points) Draw the stuctures of **B** and of **C**.

$\xrightarrow[H_2O]{H^+}$ **B** + **C**

$C_2H_6O_2$

$C_8H_{16}O$

^{13}C NMR	**^{1}H NMR**
215.0, s	0.89, t, J =7.6 Hz, 3H
40.8, d	1.08, d, J = 7.1 Hz, 6H
40.1, t	1.3-1.6, m, 4H
26.0, t	2.45, t, J = 7.4 Hz, 2H
22.5, t	2.61, hept, J = 7.1 Hz, 1H
18.3, q (2)	
13.9, q	

2.

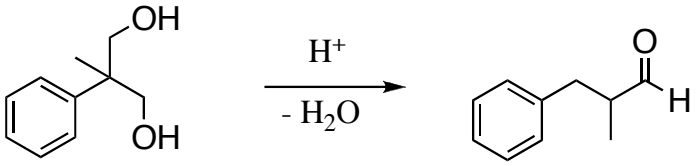

(10 points) Draw an arrow-pushing mechanism for the following transformation.

C **D**

3.

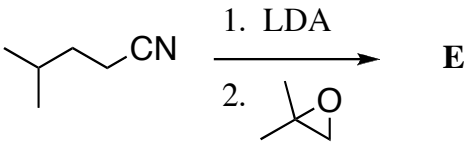

(10 points) Write the structure of **E**, and show your reasoning.

E

3. Dibal