Chem 331

Name _____

Fall 2007
Homework #3
due: 10 a.m. Monday, September 17th

1. (12 points) Write out IUPAC names for each of the following:

a.

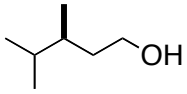

c.

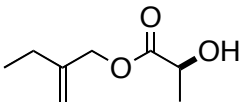

b.

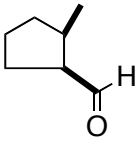

d.

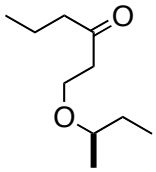

2. (12 points) a. Which is more stable, A or B? Why?

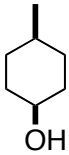

A

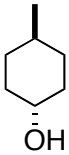

B

b. Which is more stable, C or D? Why?

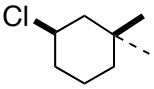

C

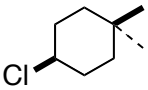

D

3.

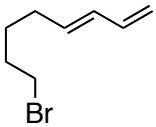

(6 points) Reduction of **E** with Bu_3SnH gives **F**. Deduce the structure of **F**, and draw an arrow-pushing mechanism for the transformation of **E** to **F**.

E

$\xrightarrow[\text{AIBN}]{Bu_3SnH}$ $\triangle$

F C_8H_{14}

^{13}C NMR

135, d
129, d
46, d
32, t (2)
35, t (2)
19, q